Money

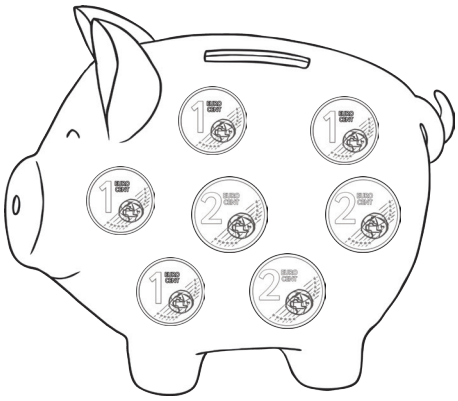

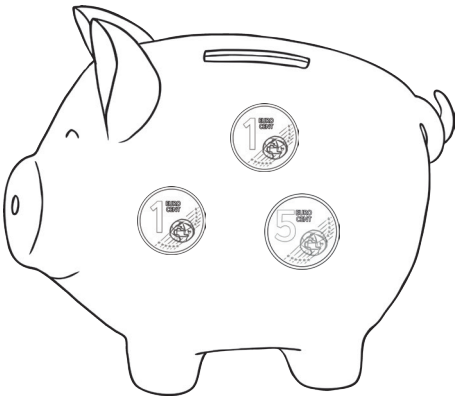

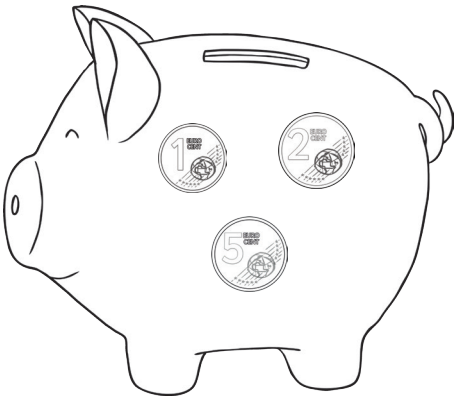

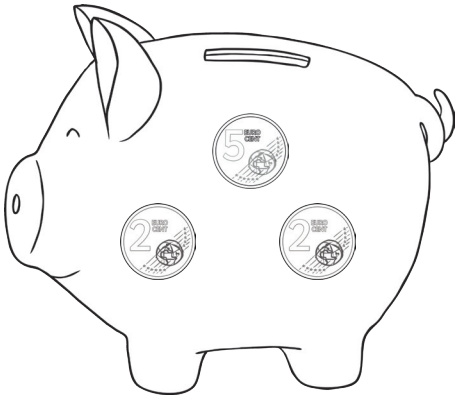

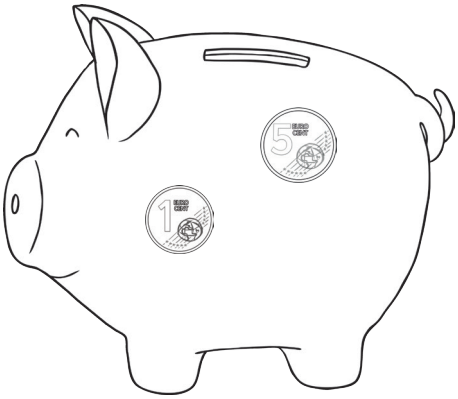

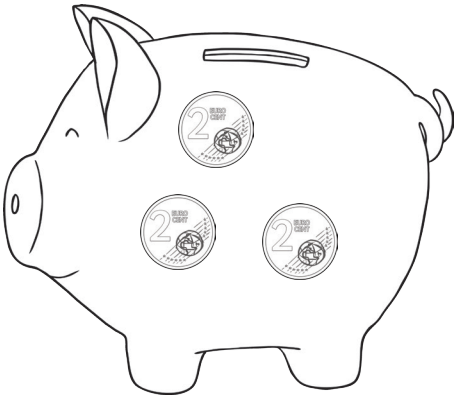

Which piggybank has the most money? _____

Which piggybank has the least money? _____

Draw the correct amount of money in each piggybank.

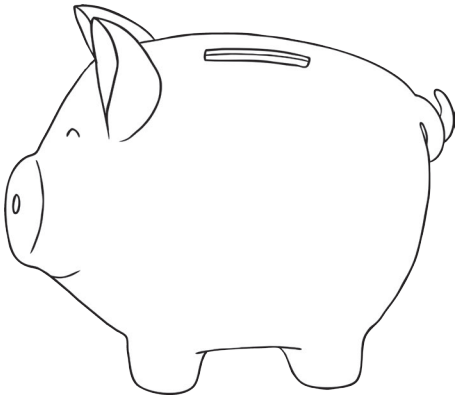

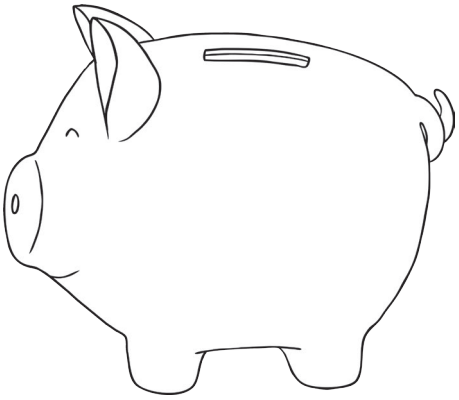

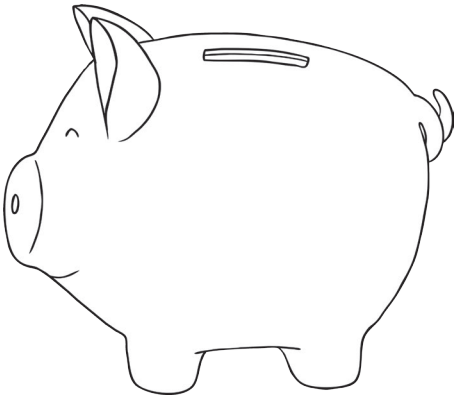

5c	8c	9c

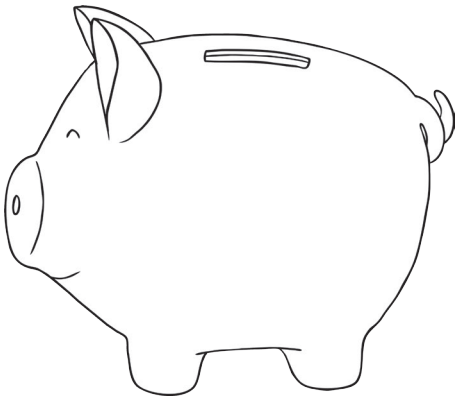

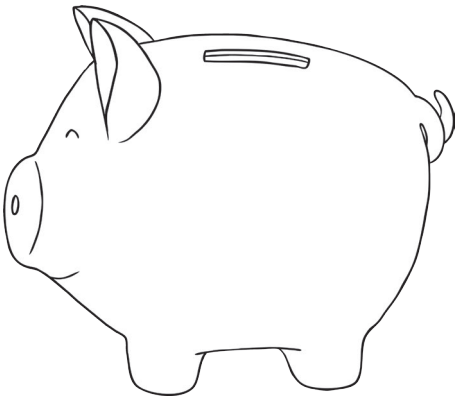

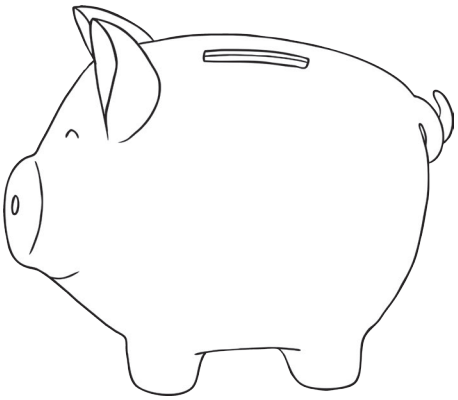

6c	3c	7c

Money **Answers**

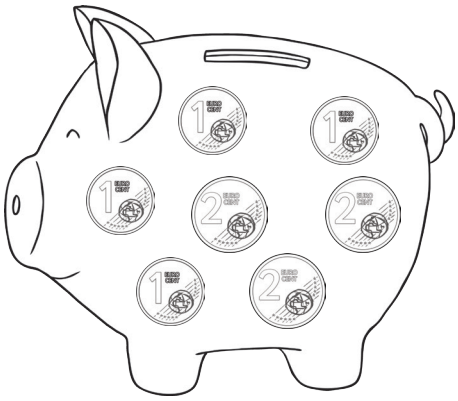

10c

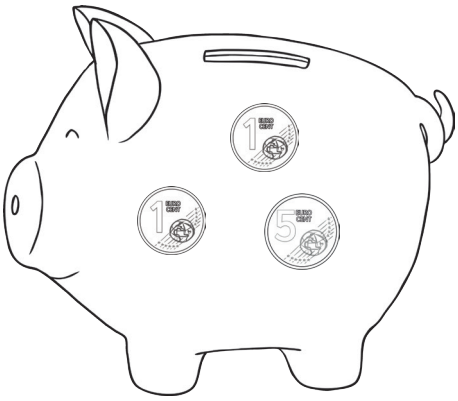

7c

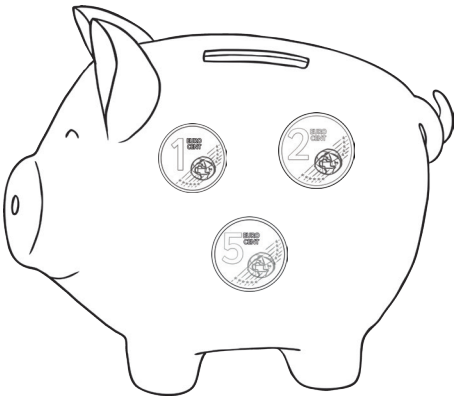

8c

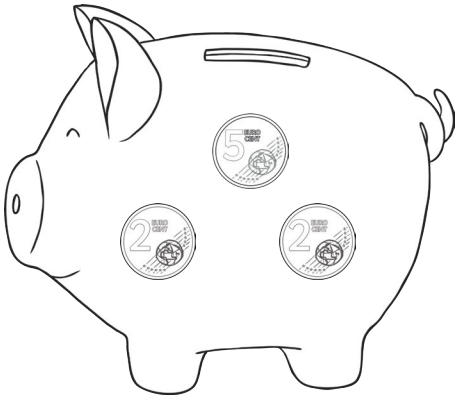

9c

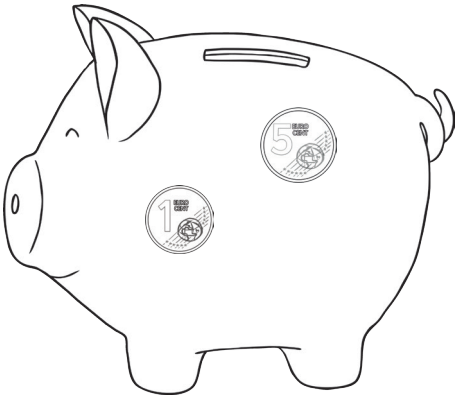

6c

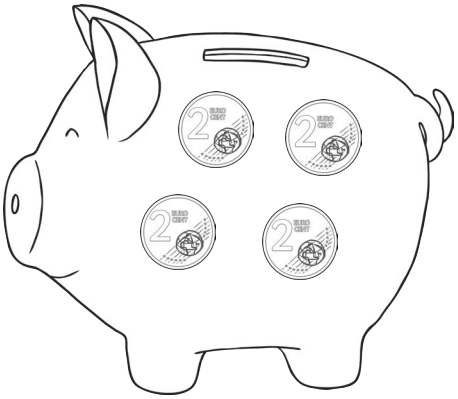

8c

Which piggybank has the most money? **10c**

Which piggybank has the least money? **6c**

Draw the correct amount of money in each piggybank.

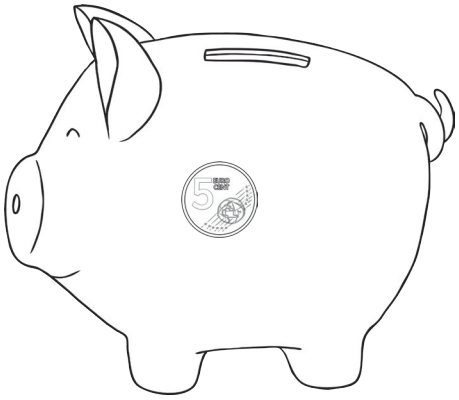

5c

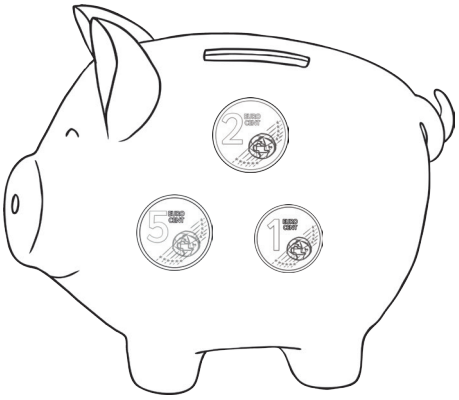

8c

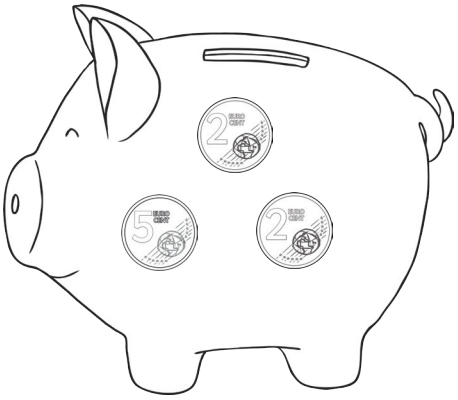

9c

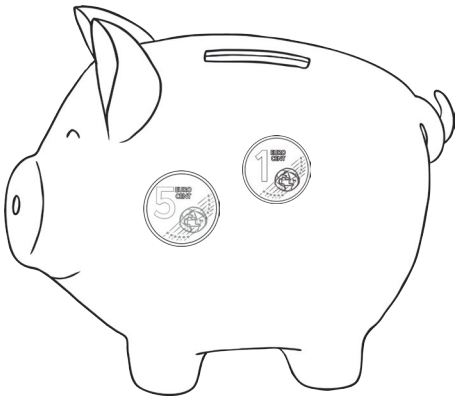

6c

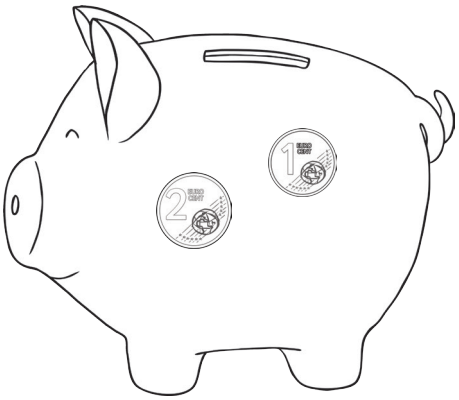

3c

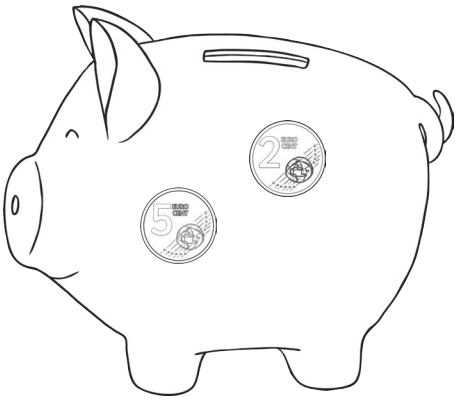

7c